Name _____

Help Tools Games

Homework & Practice 3-2

Add Tens on an Open Number Line

HOME ACTIVITY Ask your child to find 45 + 30 on an open number line.

Another Look! Find 64 + 20 using an open number line.

Place 64 on the number line. Then count on by 10 twice.

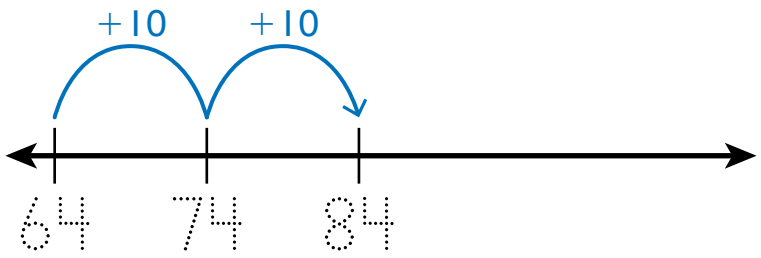

64 + 20 = 84

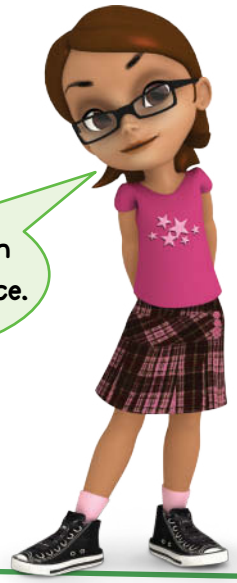

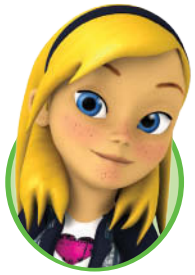

Use an open number line to find each sum.

1. 63 + 30 = _____

2. 47 + 20 = _____

Use an open number line to solve each problem.

3.

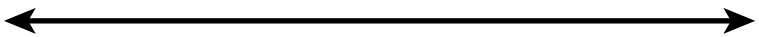

MP.5 Use Tools Bridget has 34 books. She gets 30 more books. How many books does Bridget have now?

☐ + ☐ = ☐

4.

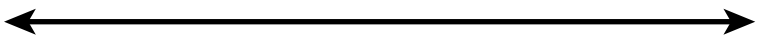

Algebra Find the missing number.

57 + 20 = ☐

5.

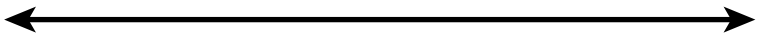

Higher Order Thinking Mary did 20 jumping jacks on Monday, 30 jumping jacks on Tuesday, and 20 jumping jacks on Wednesday.

How many jumping jacks did she do on all three days?

_____ jumping jacks

6.

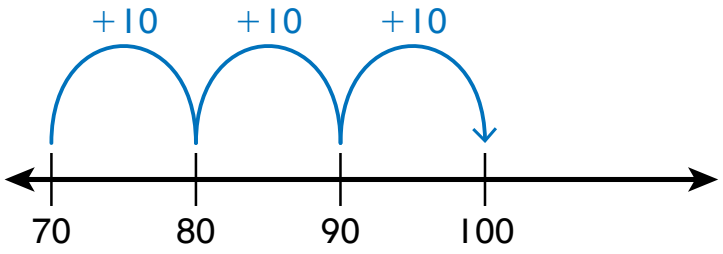

Assessment Which equation does this number line show?

Ⓐ 70 + 10 = 80

Ⓑ 70 + 20 = 90

Ⓒ 70 + 30 = 100

Ⓓ 70 + 40 = 110

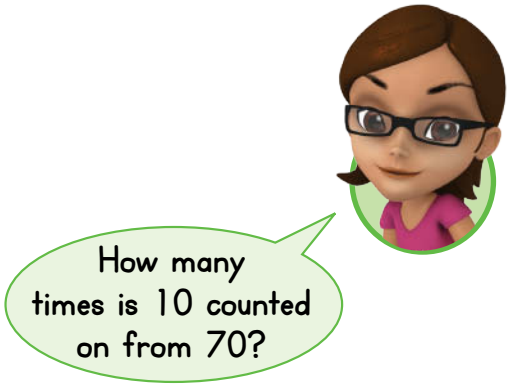

© Pearson Education, Inc. 2